Drukbare assessering
CAMI Wiskunde: Graad 5

Eienskappe van 3D vorms

1. Identifiseer die volgnde vorms.

Voorwerp	Naam
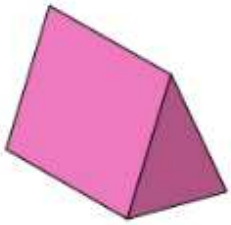	
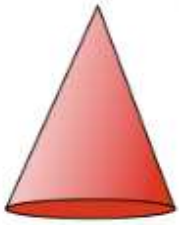	
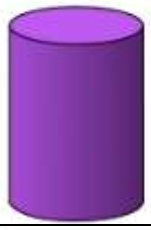	
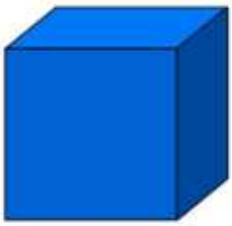	
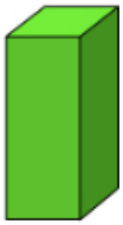	

Posbus1260 Cresta 2118 www.camiweb.com
Tel(011) 476 2020 Fax(011) 476 6824

Drukbare assessering
CAMI Wiskunde: Graad 5

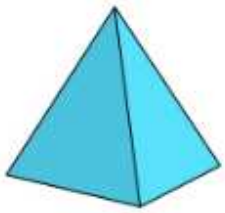	

2. Voltooi die tabel.

Vorm	Aantal hoekpunte	Aantal vlakke	Getal rande
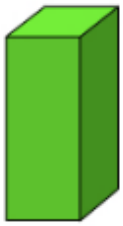			
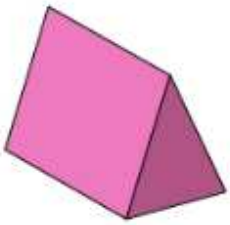			
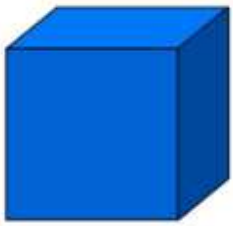			

Posbus1260 Cresta 2118 www.camiweb.com
Tel(011) 476 2020 Fax(011) 476 6824

Drukbare assessering
CAMI Wiskunde: Graad 5

MEMO

1. Identifiseer die vorms. [8.1.2.3]

Vorm	Naam
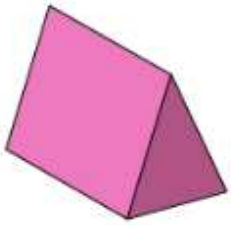	Driehoekige prisma
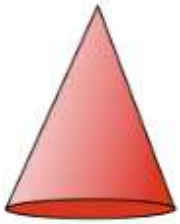	Kegel / Keël
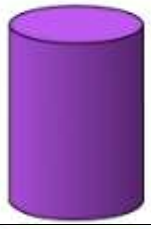	Silinder
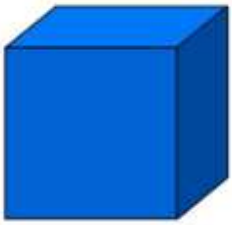	Cubus
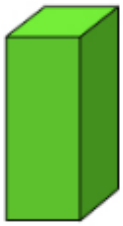	Reghoekige prisma

Posbus1260 Cresta 2118 www.camiweb.com
Tel(011) 476 2020 Fax(011) 476 6824

Drukbare assessering
CAMI Wiskunde: Graad 5

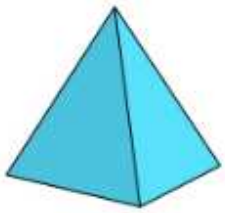	Piramid

2. Voltooi die tabel. [8.1.2.5]

Vorm	Aantal hoekpunte	Aantal vlakke	Getal rande
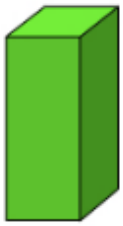	8	6	12
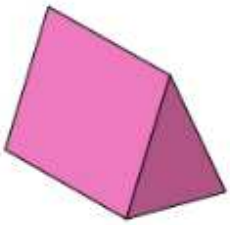	6	5	9
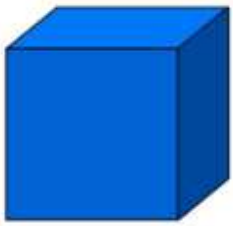	8	6	12