Printable Assessments
CAMI Maths: Grade 9

Geometry of 3D objects

1. Identify the given 3D objects.

1.1

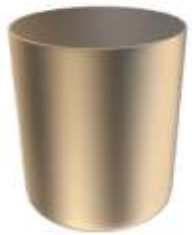

1.2

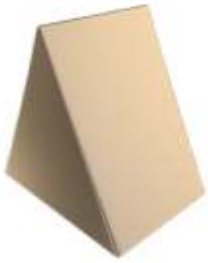

1.3

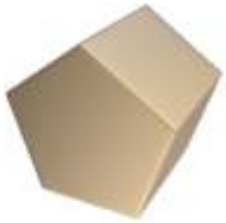

1.4

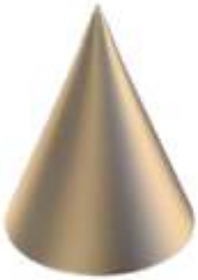

1.5

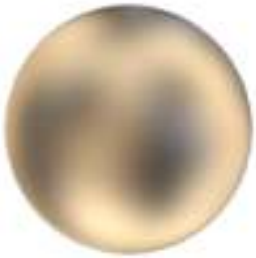

P.O.Box 1260 Cresta 2118 www.camiweb.com
Tel (011)476 2020 Fax(011)476 6824

Printable Assessments
CAMI Maths: Grade 9

2. Complete the given table.

OBJECT	Number of vertices	Number of faces	Number of edges
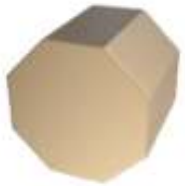			
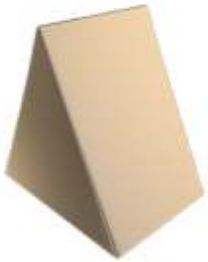			
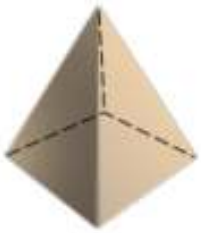			

P.O.Box 1260 Cresta 2118 www.camiweb.com
Tel (011)476 2020 Fax(011)476 6824

Printable Assessments
CAMI Maths: Grade 9

MEMO

1. **Identify the given 3D objects.** **[8.1.2.5]**

1.1 cylinder

1.2 triangular prism

1.3 pentagonal prism

1.4 pentagonal prism

1.5 sphere

2. **Complete the given table.**

OBJECT	Number of vertices	Number of faces	Number of edges
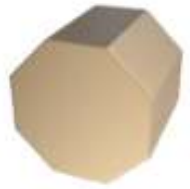	16	10	24
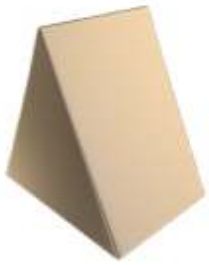	5	5	9
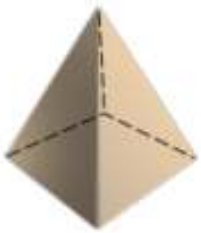	5	5	8

P.O.Box 1260 Cresta 2118 www.camiweb.com
Tel (011)476 2020 Fax(011)476 6824